Name: _____ Datum: _____

8

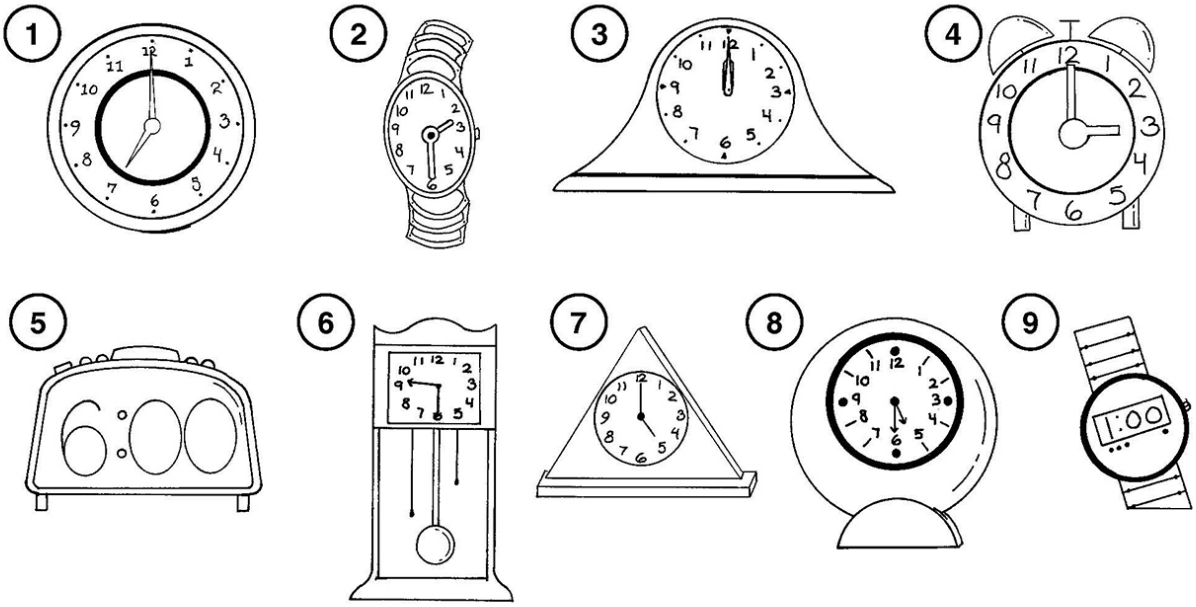

Wie viel Uhr ist es? Write what time it is based on what the clock displays.

1. _____
2. _____
3. _____
4. _____
5. _____
6. _____
7. _____
8. _____
9. _____

 © EMC Publishing, LLC